Subtraction – not crossing 10 (counting back)

1

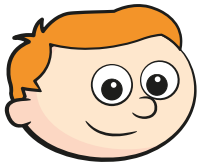

Ron uses a number track to work out 15 – 3

1	2	3	4	5	6	7	8	9	10	11	12	13	14	15

15 – 3 = 12

Use the number tracks to help you work out the subtractions.

a) 14 – 3 = ☐

1	2	3	4	5	6	7	8	9	10	11	12	13	14	15

b) 15 – 4 = ☐

1	2	3	4	5	6	7	8	9	10	11	12	13	14	15

c) 14 – 4 = ☐

1	2	3	4	5	6	7	8	9	10	11	12	13	14	15

2 Use the number lines to help you.

a)

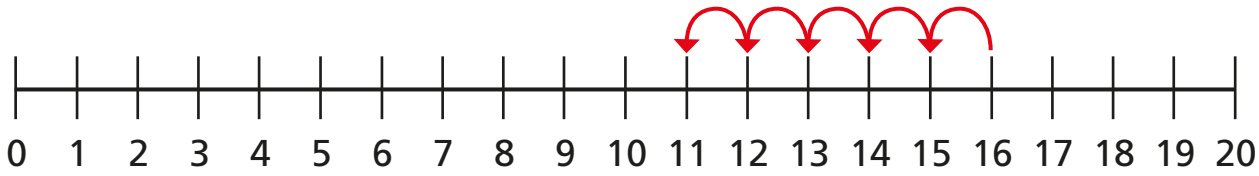

16 – 5 = ☐

b)

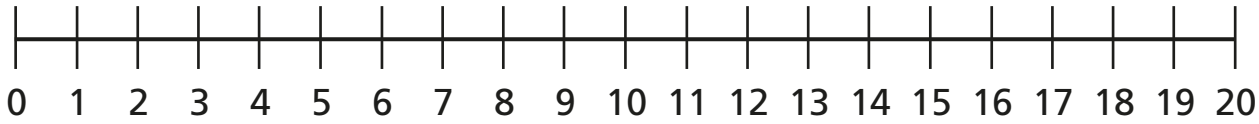

18 – 4 = ☐

c)

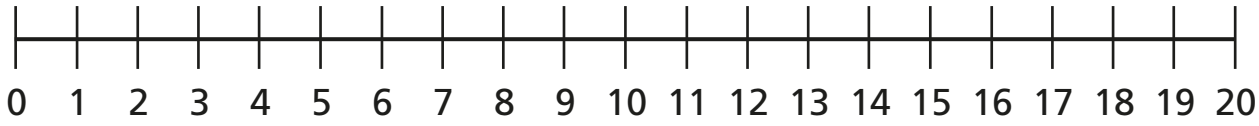

19 – 5 = ☐

3

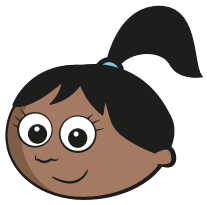

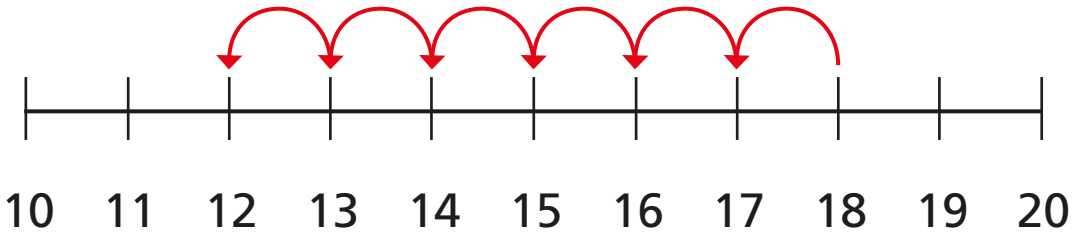

Sam uses a number line to work out a subtraction.

Complete Sam's subtraction.

☐ – ☐ = ☐

© White Rose Maths 2020